Name_____

Date_____ #_____

3rd Grade Math Proficient Test 4 - http://www.prepdog.org/3rd/3mp4.htm

#	Answer	Show me how your brain works. Explain or sketch how you solved the problem.	Understanding
1.			Yes No
2.			Yes No
3.			Yes No
4.			Yes No
5.			Yes No
6.			Yes No
7.			Yes No
8.			Yes No
9.			Yes No

10.			Yes No
11.			Yes No
12.			Yes No
13.			Yes No
14.			Yes No
15.			Yes No
16.			Yes No
17.			Yes No
18.			Yes No
19.			Yes No

20.			Yes No
21.			Yes No
22.			Yes No
23.			Yes No
24.			Yes No
25.			Yes No
26.			Yes No

Total correct: ____/26

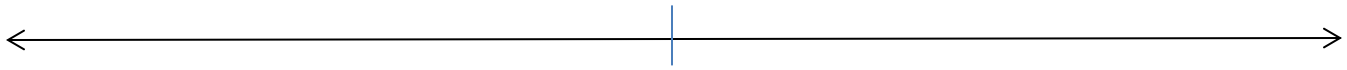

Use a number line to show how you add -5 to +10.

Prepdog.org- copyright 2014